6.1–6.3 Quiz

Check It Out
Progress Check
BigIdeasMath.com

Draw the front, side, and top views of the solid. *(Section 6.1)*

1.

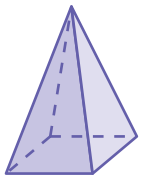

2.

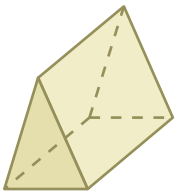

3.

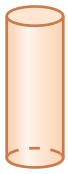

Find the surface area of the cylinder. Round your answer to the nearest tenth. *(Section 6.3)*

4.

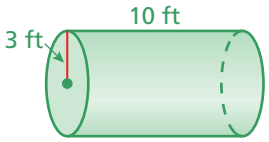

5.

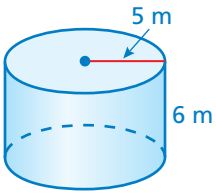

Find the surface area of the prism. *(Section 6.2)*

6.

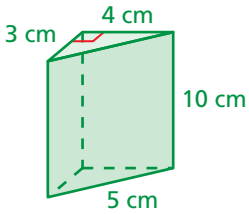

7.

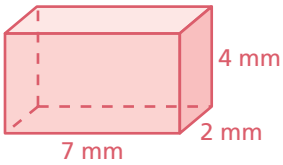

8.

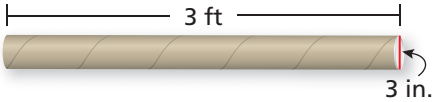

MAILING TUBE What is the least amount of material needed to make the mailing tube? *(Section 6.3)*

9.

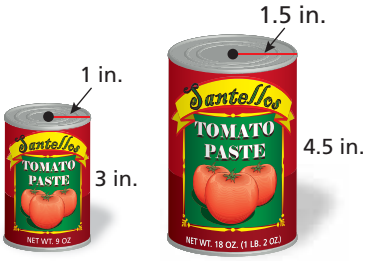

GEOMETRY Consider a prism that has n faces. Write an expression that represents the number of lateral faces. *(Section 6.2)*

10. **TOMATO PASTE** How much more paper is used for the label of the large can of tomato paste than for the label of the small can? *(Section 6.3)*

11.

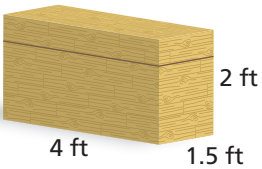

WOODEN CHEST All the faces of the wooden chest will be painted except for the bottom. Find the area to be painted, in *square inches*. *(Section 6.2)*